ECG Question

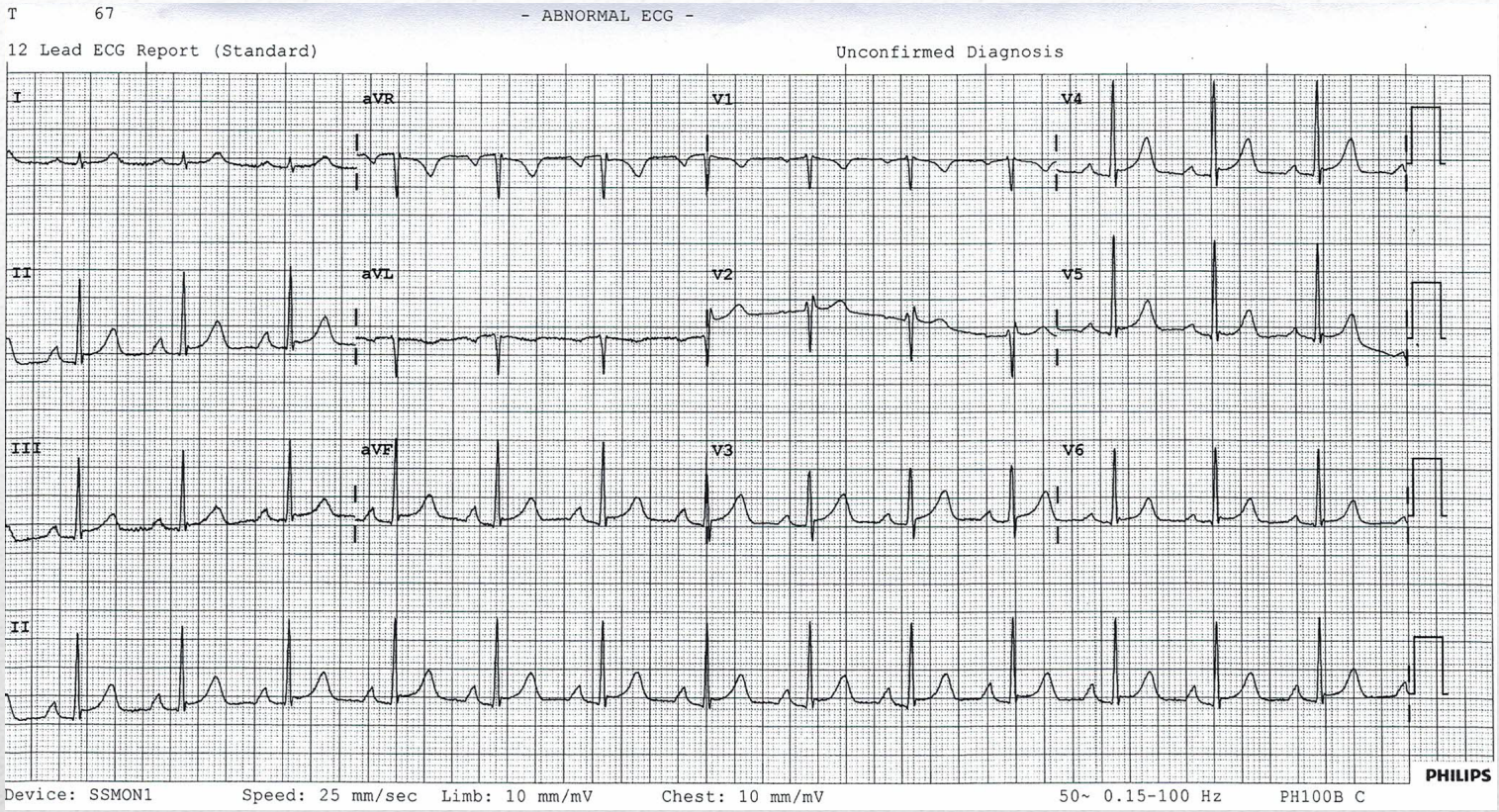

Graeme Thomson

Stem

- A 40 years old male has presented with prolonged chest pain.
- His initial ECG has been recorded with pain.

T 67
- ABNORMAL ECG -
12 Lead ECG Report (Standard)
Unconfirmed Diagnosis
I
aVR
V1
V4
II
aVL
V2
V5
III
aVF
V3
V6
II
PHILIPS
Device: SSMON1
Speed: 25 mm/sec
Limb: 10 mm/mV
Chest: 10 mm/mV
50~ 0.15-100 Hz
PH100B C

ECG

Question (a)

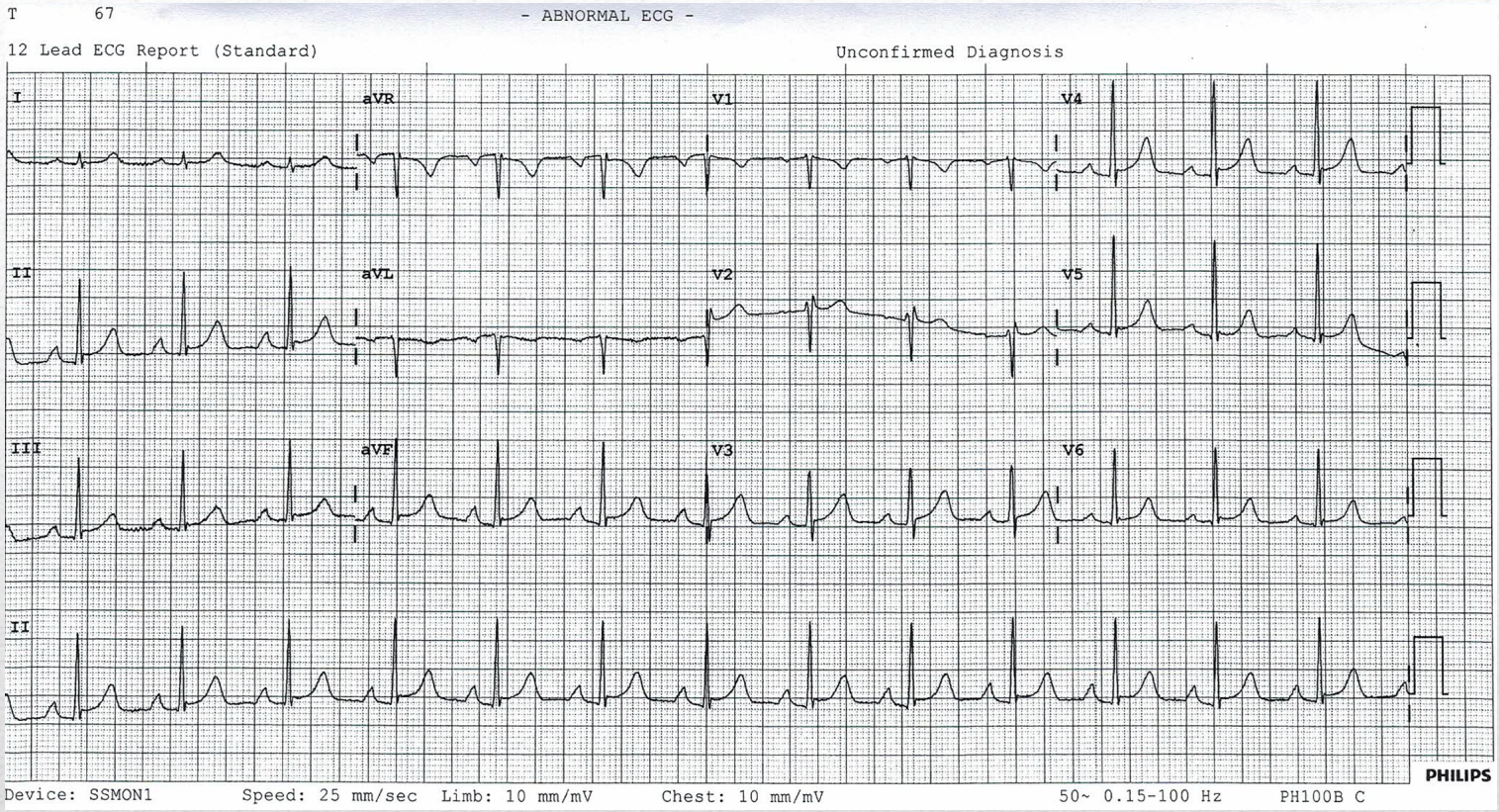

- What is the most significant abnormality?
- 1 mark

T 67
- ABNORMAL ECG -
12 Lead ECG Report (Standard)
Unconfirmed Diagnosis
I
aVR
V1
V4
II
aVL
V2
V5
III
aVF
V3
V6
II
PHILIPS
Device: SSMON1
Speed: 25 mm/sec
Limb: 10 mm/mV
Chest: 10 mm/mV
50~ 0.15-100 Hz
PH100B C

ECG

Answer (a)

- PR depression.
- Best seen in rhythm strip.

- ST elevation

- Q waves in V5, V6
- De Winter's T wave
- Epsilon waves
- Partial RBBB and saddle ST elevation

Errors

Question (b)

- What is the most likely diagnosis?
- 1 mark

Answer (b)

- Pericarditis

- STEMI

- Arrhythmogenic right ventricular dysfunction
- Brugada

Errors

Question (c)

- Name 2 other ECG abnormalities likely to be associated with this condition?
- 2 marks

- Widespread ST elevation
- Sinus tachycardia
- Low voltages
- Electrical alternans

Answer (c)

Question (d)

- Name 4 causes for this condition that you would consider in this man?
- 4 marks

- Viral
- Idiopathic
- Uraemic
- Malignancy
- Other infections
- Post infarction
- Autoimmune
- Many others

Answer (d)

Question (e)

- If he suddenly becomes hypotensive, what intervention is most likely to be life-saving?
- 1 mark

- Pericardiocentesis

- Pericardial window
- Thoracotomy

Answer (e)

- Ultrasound is not a life-saving intervention!

Errors

- 6+

Cut Score

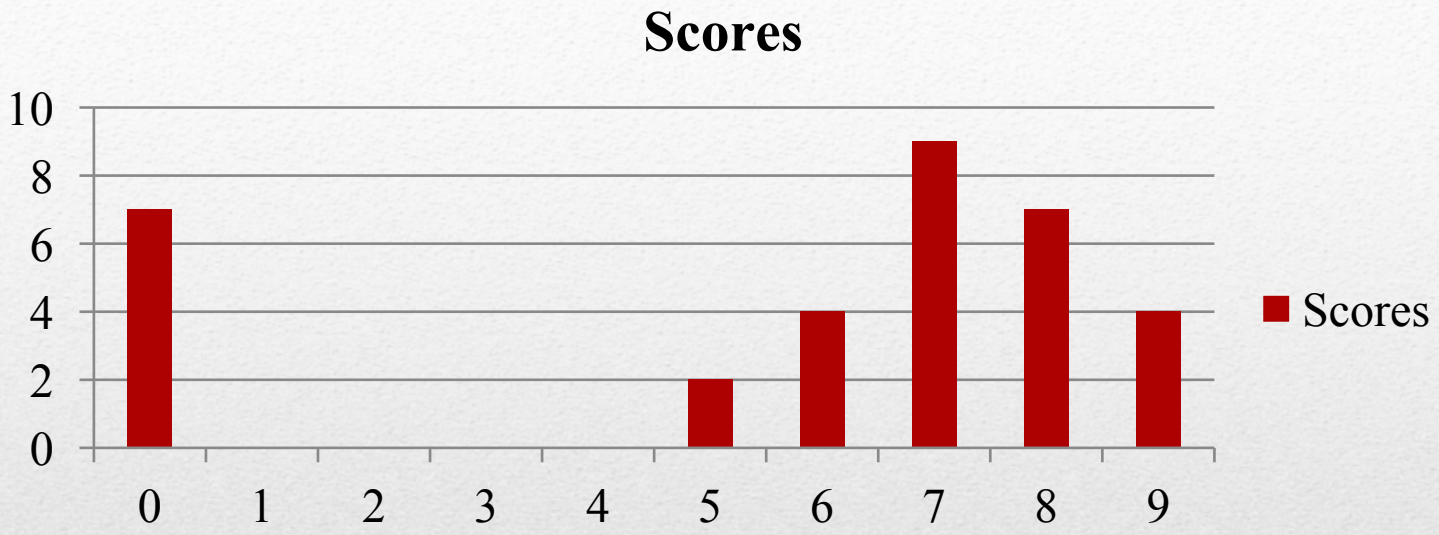

Results

General Feedback

- 1: Read the stem!
- 2: Read the stem!
- 3: Tailor your answers to the stem!

- 4: One response per line!
- 5: Don’t make stuff up!