QUESTION 27

FELLOWSHIP MOCK EXAM
MONASH HEALTH,2019.1
PARYA FADAVI, ED PHYSICIAN
CASEY HOSPITAL,MONASH HEALTH

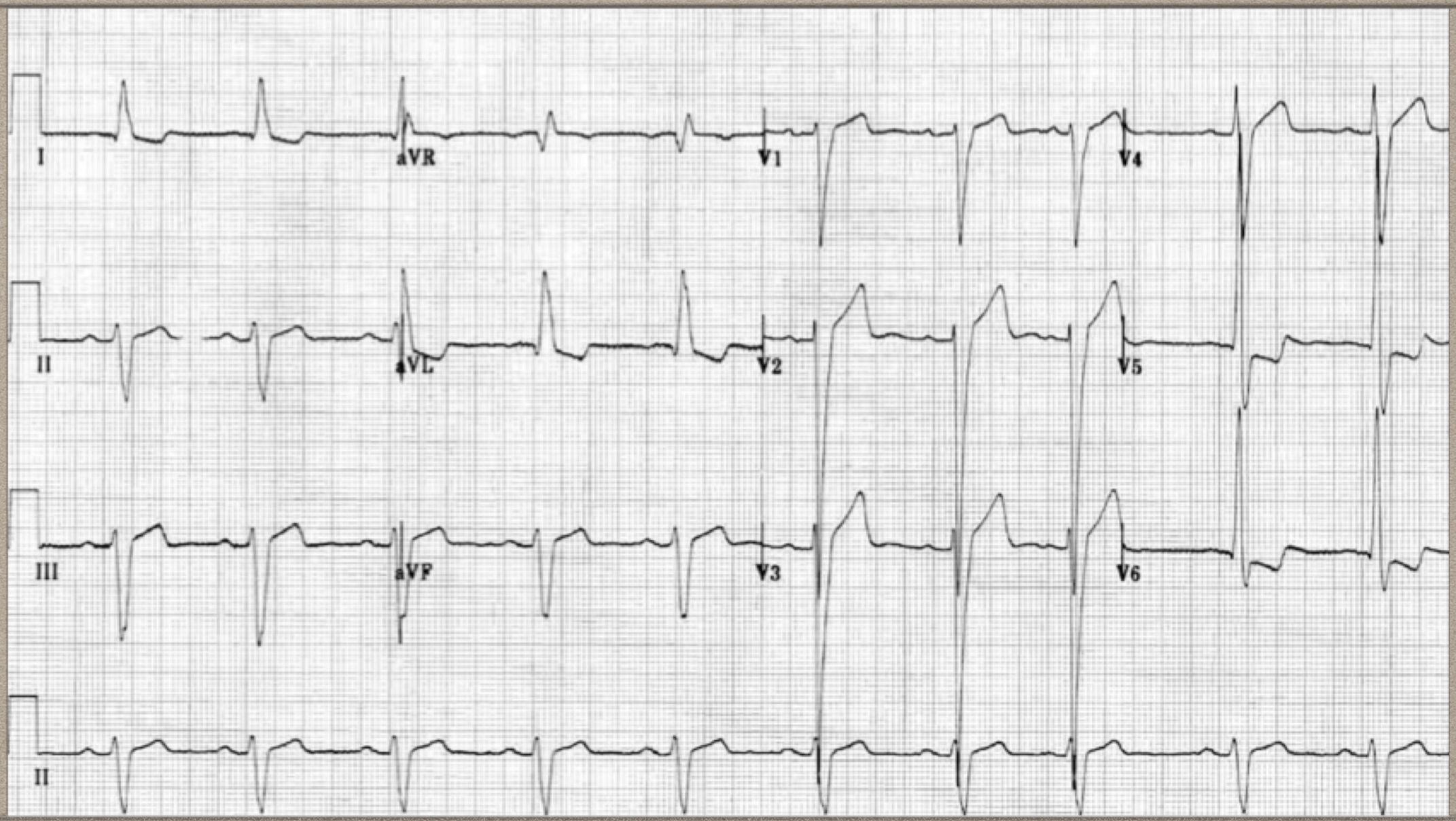

A 68 y/o woman brought to your Emergency Department after a collapse at home when walking to the bathroom.

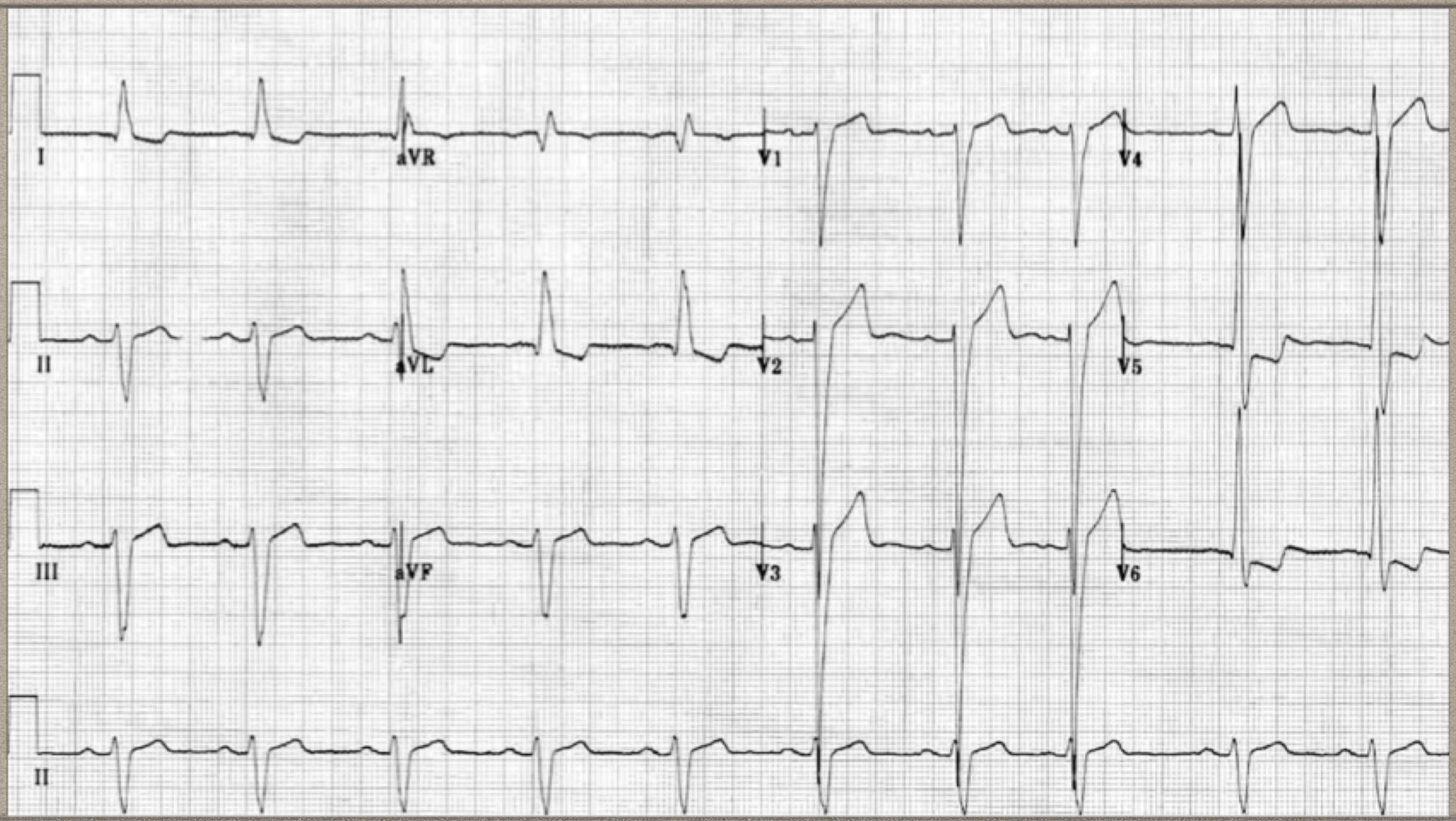

1-

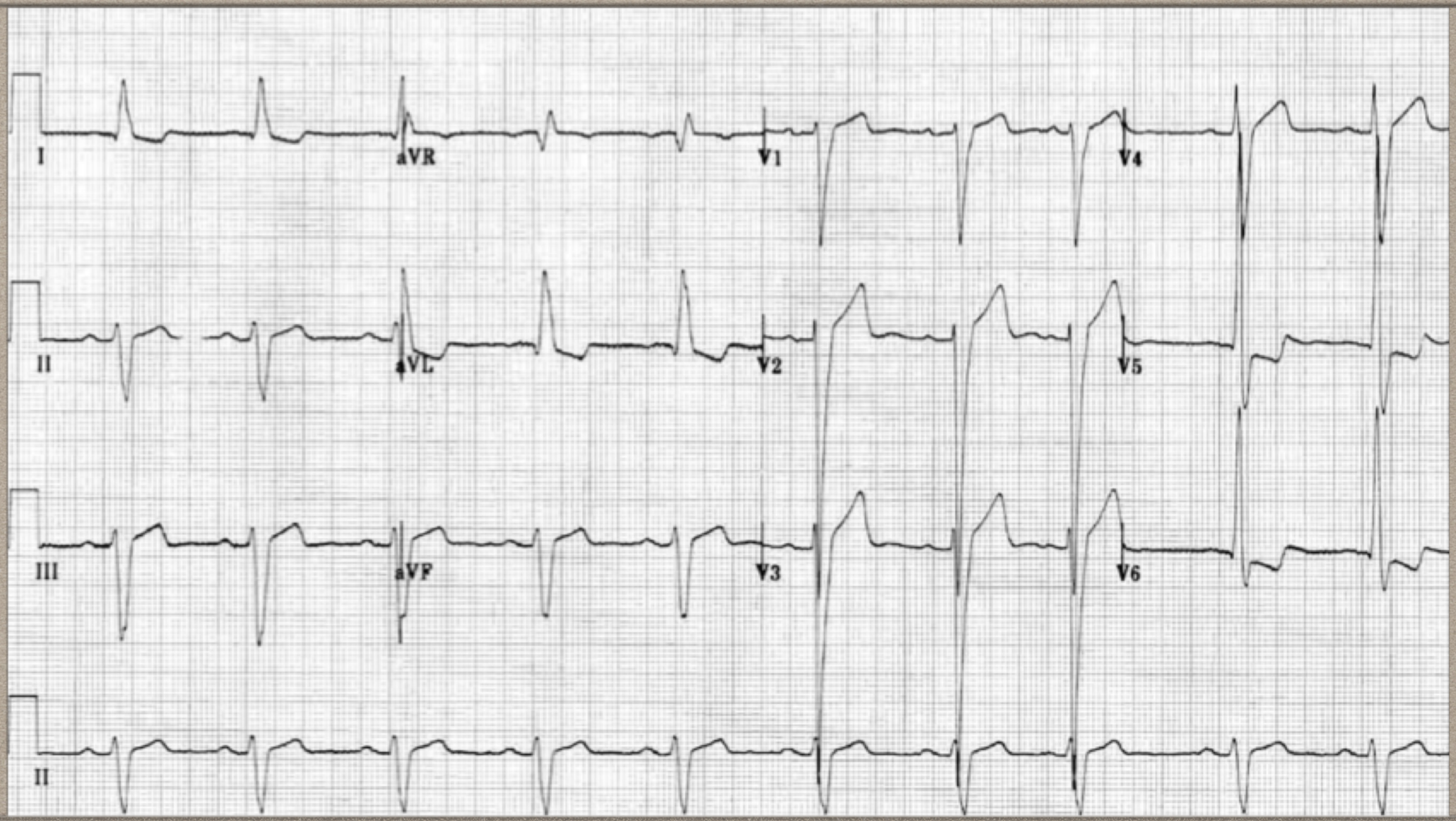

List 4 abnormal findings on this ECG.(4 marks)

1-

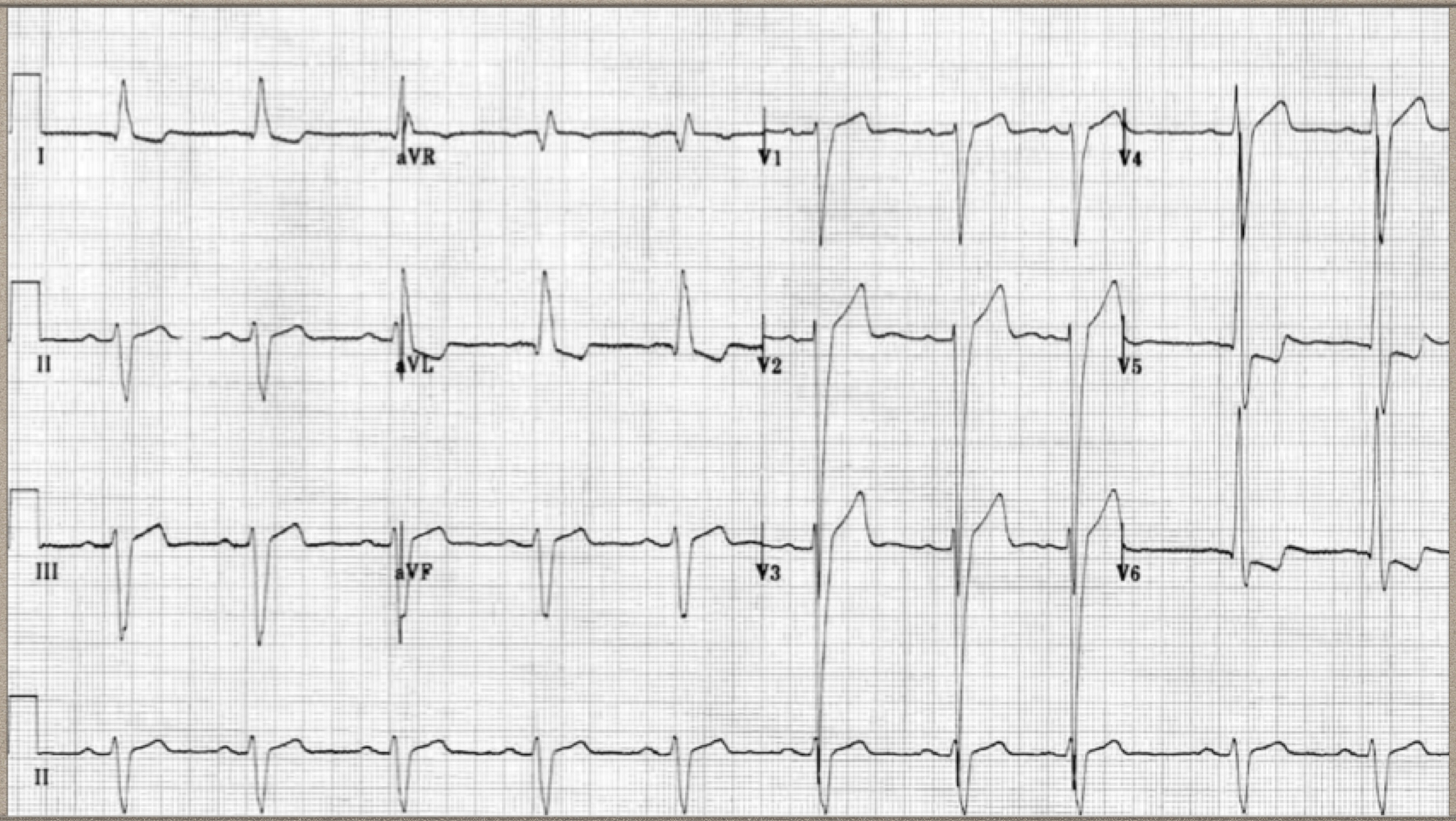

Markedly increased LV voltages: huge precordial R and S waves that overlap with the adjacent leads (SV2 + RV6 >> 35 mm).

2-

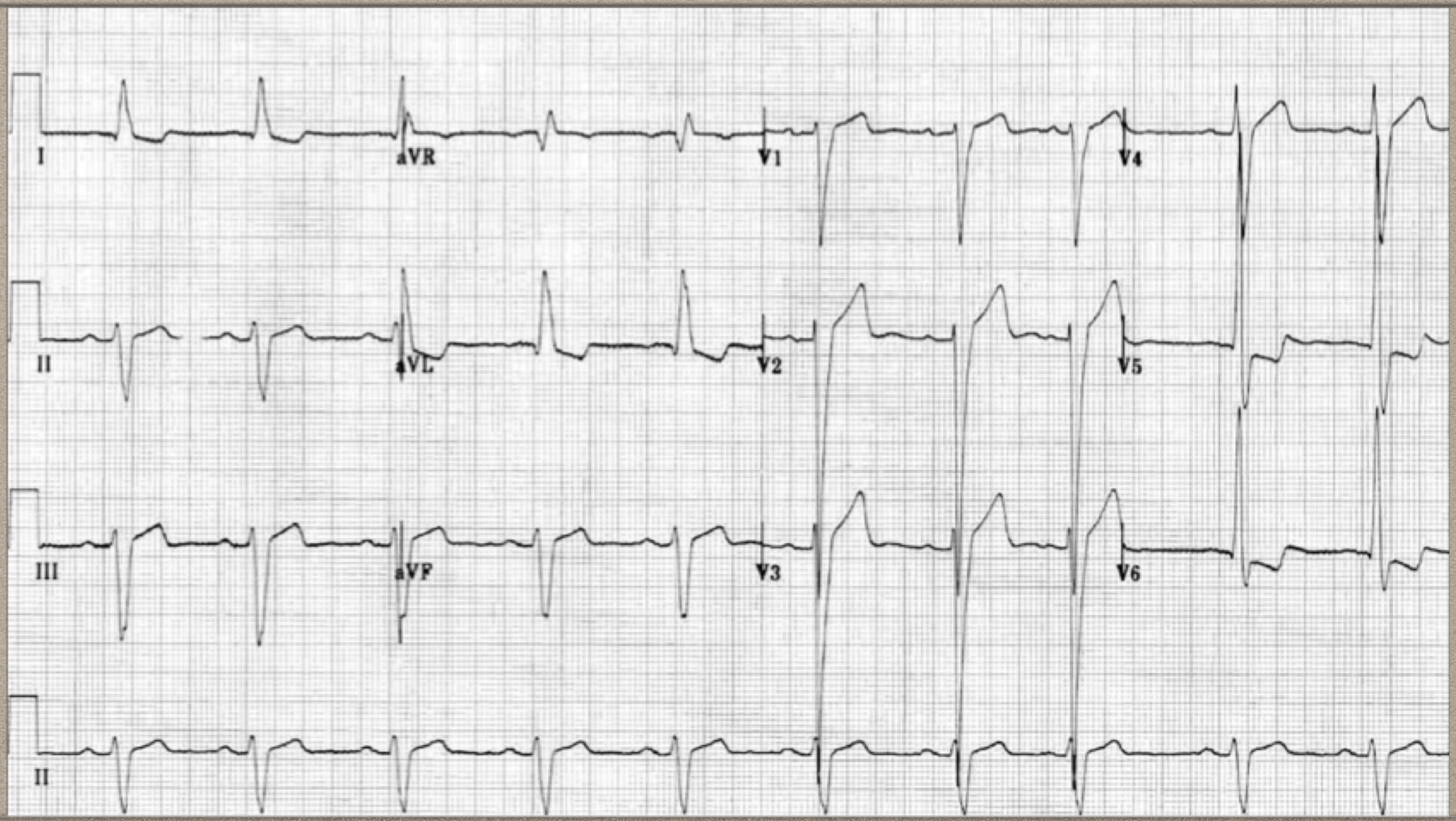

R wave peak time > 50 ms in V5-6 with associated QRS broadening.

3-

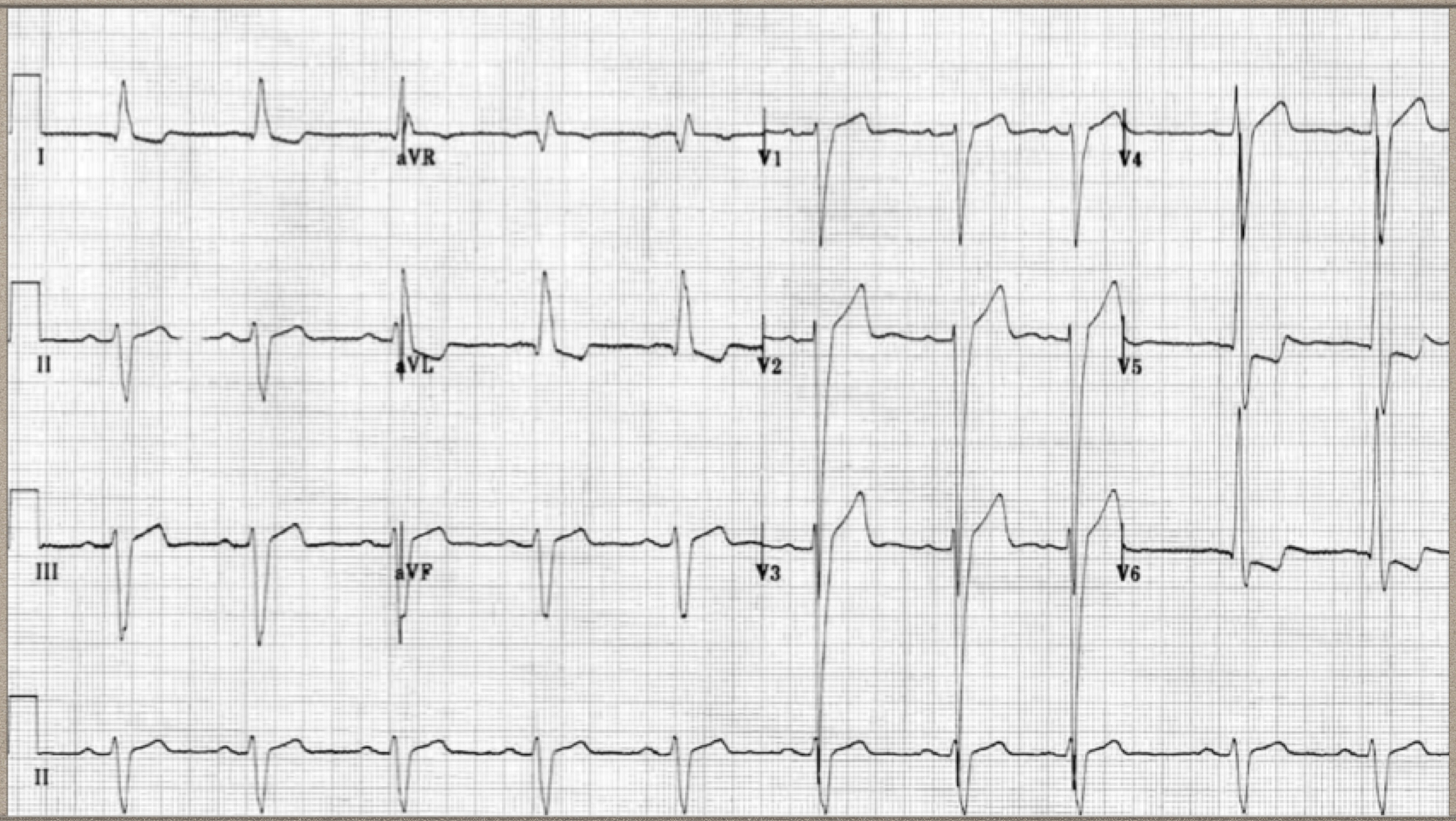

LV strain pattern with ST depression and T-wave inversions in I, aVL and V5-6.

4-

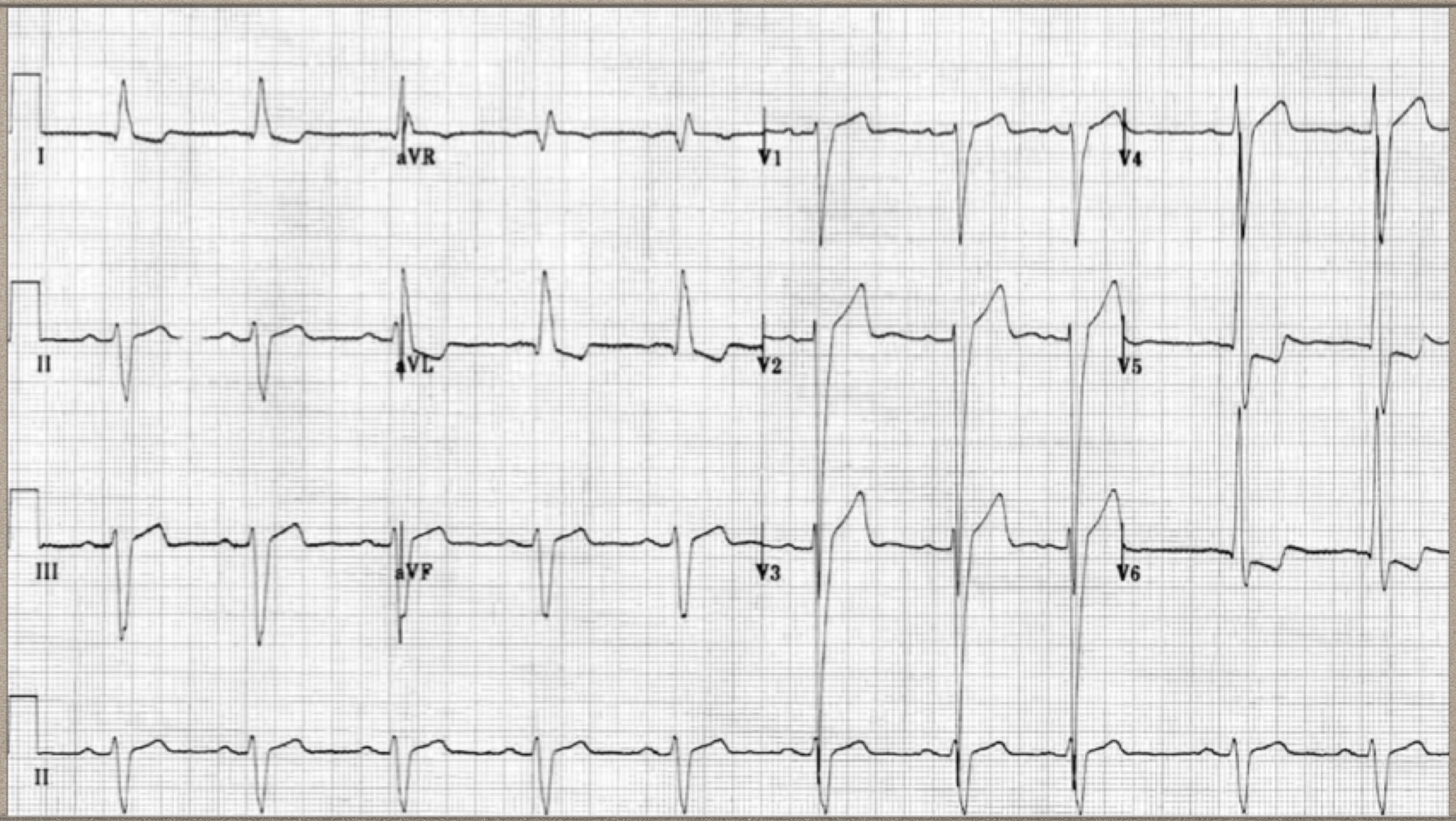

ST elevation in V1-3.

5-

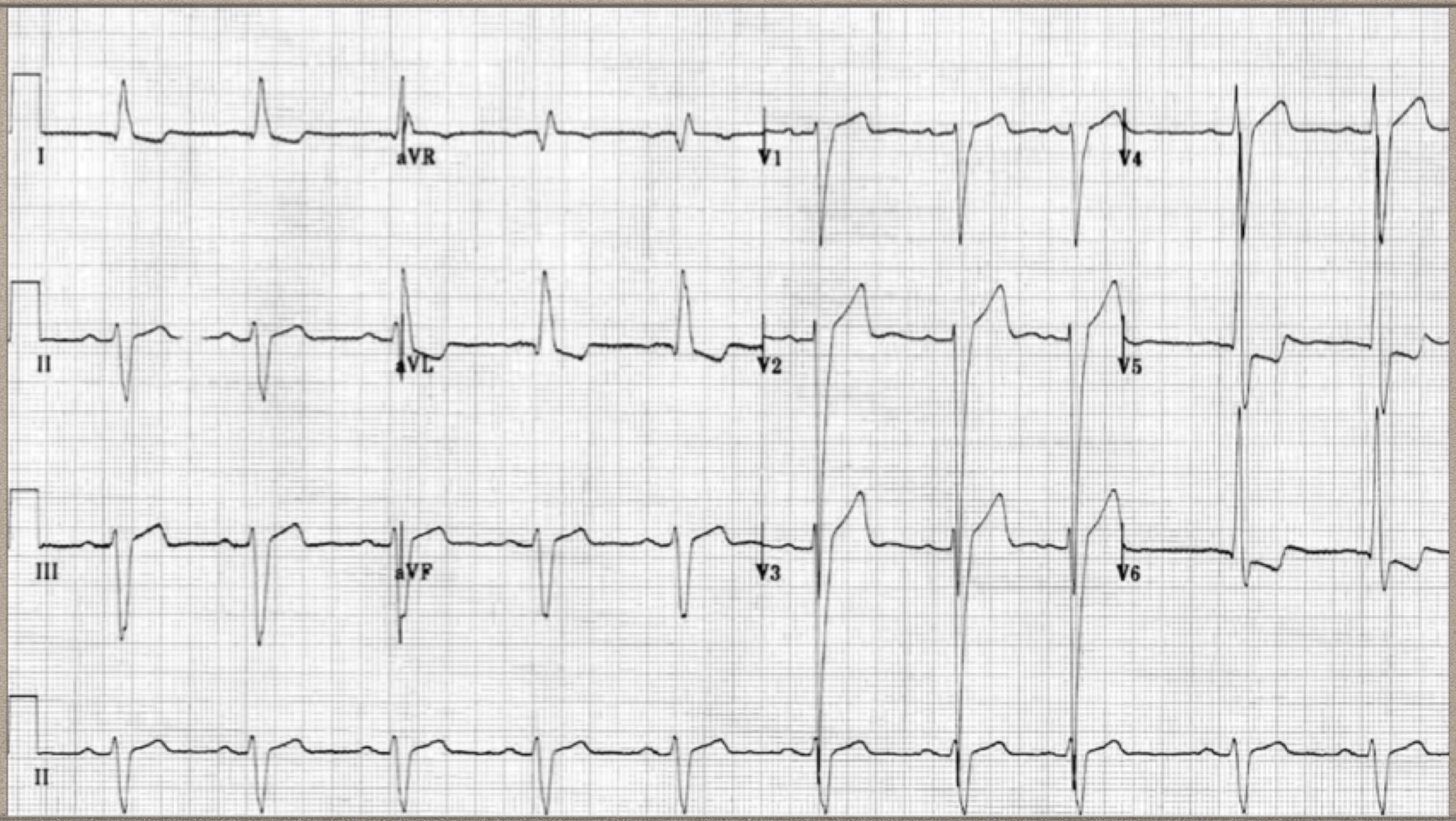

Prominent U waves in V1-3.

6-Left axis deviation.

Other answers: LBBB, RAD, STD?,1st degree AV block,

- Markedly increased LV voltages: huge precordial R and S waves that overlap with the adjacent leads (SV2 + RV6 >> 35 mm).
- R-wave peak time > 50 ms in V5-6 with associated QRS broadening.
- LV strain pattern with ST depression and T-wave inversions in I, aVL and V5-6.
- ST elevation in V1-3.
- Prominent U waves in V1-3.
- Left axis deviation.

2-list 3 key features on examination that you would seek given your ECG findings.(3 marks)

- HTN
- Ejection systolic murmur (A.S).
- Early diastolic decrescendo murmur(AI).
- Pancystolic murmur (mitral regurgitation)
- Displaced apex
- Your answers: left ventricular heave??, postural hypotension
- S3,S4,Chest pain?/SOB?/hypoxia

List 3 possible findings in this lady's bedside echo.(3 marks)

- LVH
- Regional wall motion abnormality
- Aortic valve stenosis
- Aortic regurgitation
- Mitral regurgitation
- Other answers: LV enlargement,Apical hypokinesis

You decide to use this ECG as an aid in a teaching session for your registrars about syncope.

d) List six ECG features that are NOT on this ECG that you would teach your registrars to look for. (6 marks)

- 1-HOCM–Dagger like Q wave, LVH
- 2-WPW–-Delta wave, Short PR, Wide QRS
- 3-ARVD–-epsilon wave, T wave inversion
- 4-Prolonged QT syndrome
- 5- Trifasicular block, AV block(2nd degree,mobitz type II,AV dissociation)
- 6-Short QT
- 7- Brugada –-Coved ST elevation
- Other answers:1st degree AV block, De winter, ST elevation in aVR,S1Q3T3,

RESULT:

Total Mark:16 Pass Mark: 10

- **Highest Mark: 14,1 candidate**
- **Lowest: 0 ,4 candidates**
- **7 candidates passed.**
- **Pass rate:7/33 ~ 21%**

GOOD LUCK!